How Much Battery? Worksheet

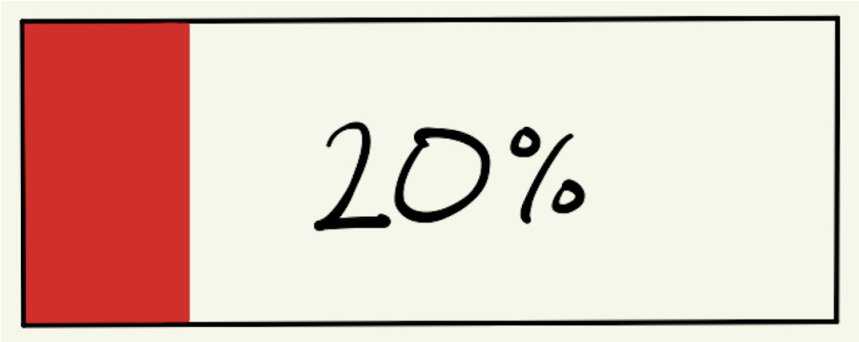

Estimate how long it will take this battery to fully charge. Use words or drawings to explain your reasoning.

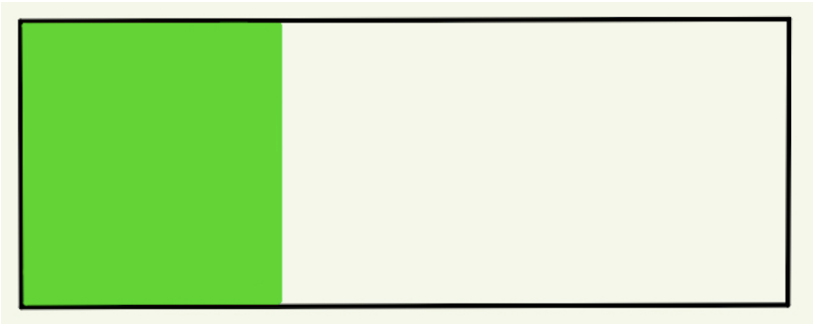

Estimate how long it will take this battery to fully charge. Use words or drawings to explain your reasoning.

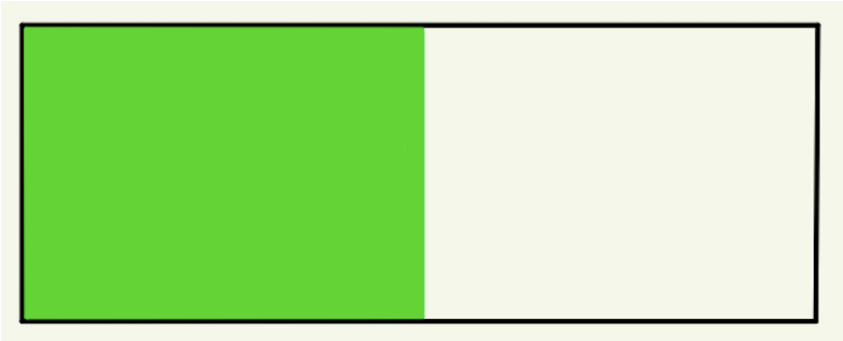

Estimate how much charge this battery will have after 10 minutes. Express your answer as a fraction, percent, and as a drawing. Use words or drawings to explain your reasoning.

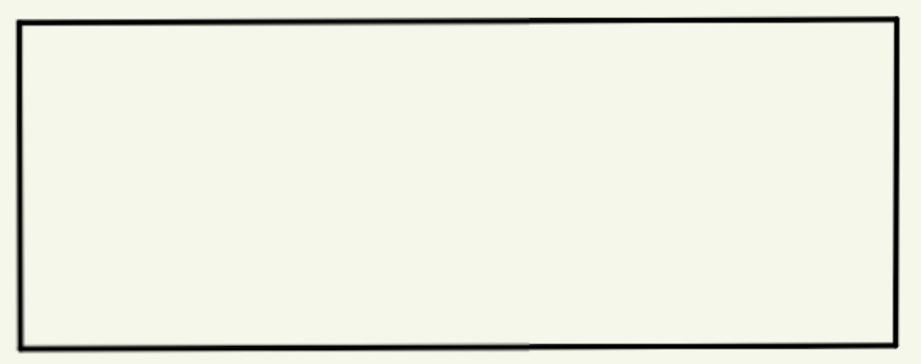

Estimate how much charge this battery will have after 24 minutes. Express your answer as a fraction, percent, and as a drawing. Use words or drawings to explain your reasoning.

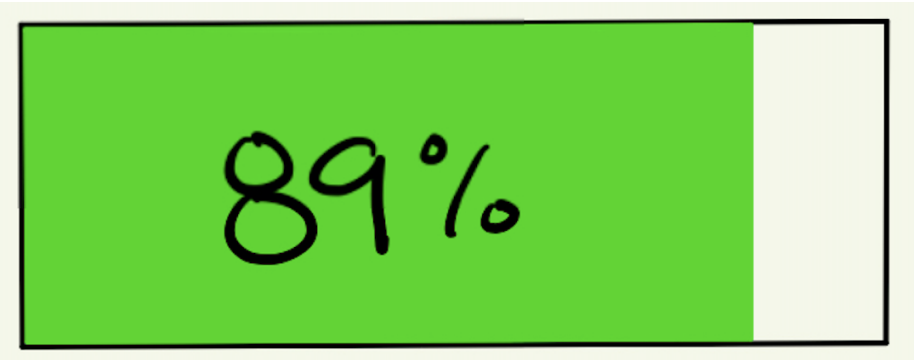

Estimate how long it will take this battery to fully charge. Use words or drawings to explain your reasoning.